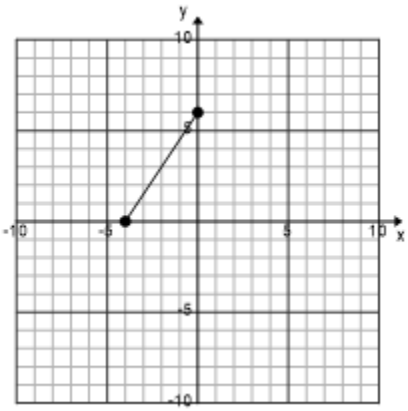

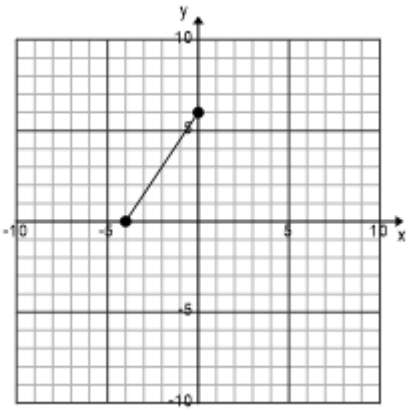

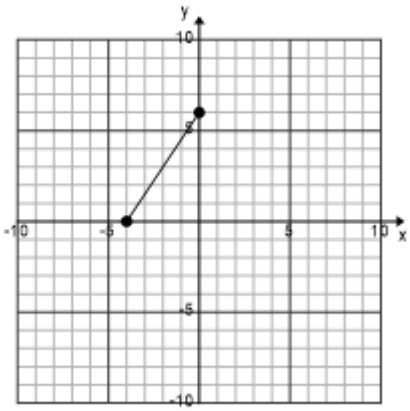

Build a rhombus, a rectangle, and a square out of the given line segments. You must build 3 different figures (you cannot use the square for all 3) and the vertices must stay on the coordinate grid (-10 to 10).

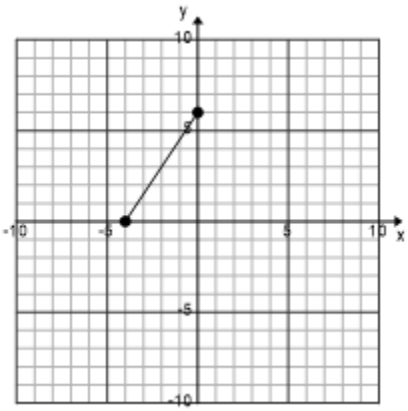

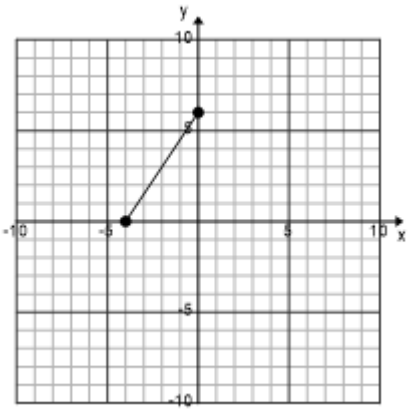

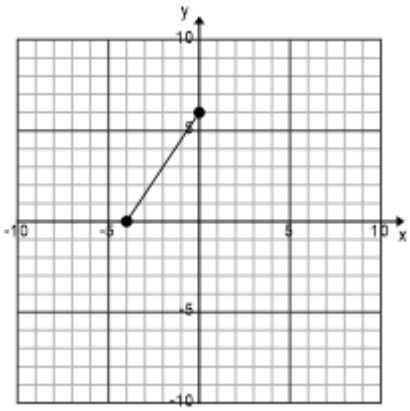

Build a rhombus, a rectangle, and a square out of the given line segments. You must build 3 different figures (you cannot use the square for all 3) and the vertices must stay on the coordinate grid (-10 to 10).

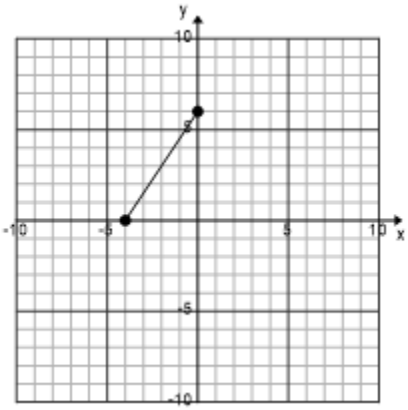

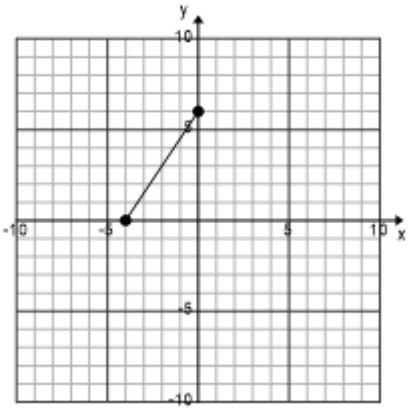

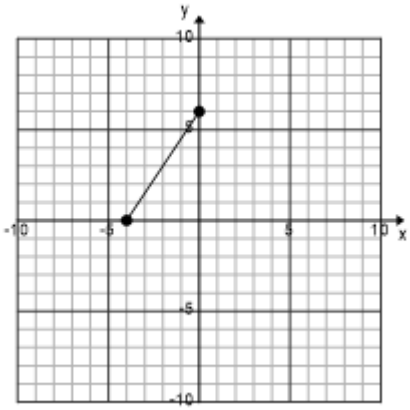

Build a rhombus, a rectangle, and a square out of the given line segments. You must build 3 different figures (you cannot use the square for all 3) and the vertices must stay on the coordinate grid (-10 to 10).